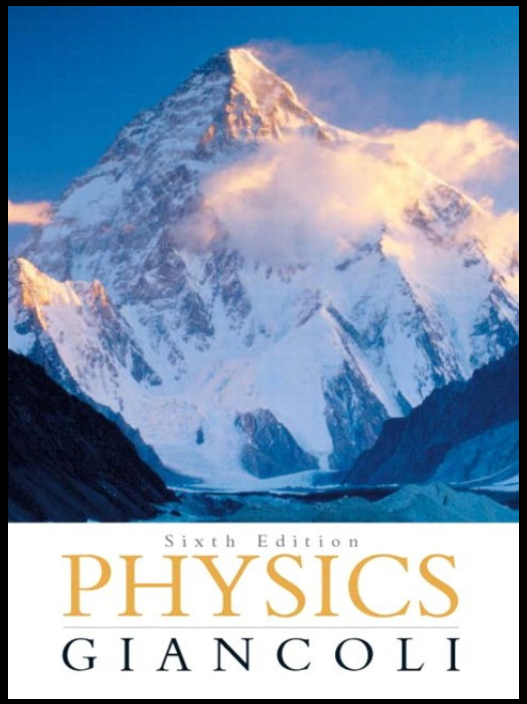

ConcepTest PowerPoints

Chapter 20

Physics: Principles with Applications, 6th edition

Giancoli

© 2005 Pearson Prentice Hall

This work is protected by United States copyright laws and is provided solely for the use of instructors in teaching their courses and assessing student learning. Dissemination or sale of any part of this work (including on the World Wide Web) will destroy the integrity of the work and is not permitted. The work and materials from it should never be made available to students except by instructors using the accompanying text in their classes. All recipients of this work are expected to abide by these restrictions and to honor the intended pedagogical purposes and the needs of other instructors who rely on these materials.

ConcepTest 20.1a Magnetic Force I

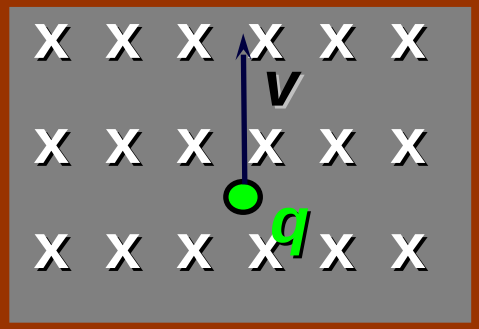

A positive charge enters a uniform magnetic field as shown. What is the direction of the magnetic force?

1) out of the page
2) into the page
3) downwards
4) to the right
5) to the left

ConcepTest 20.1a Magnetic Force I

A positive charge enters a uniform magnetic field as shown. What is the direction of the magnetic force?

1) out of the page
2) into the page
3) downwards
4) to the right
5) to the left

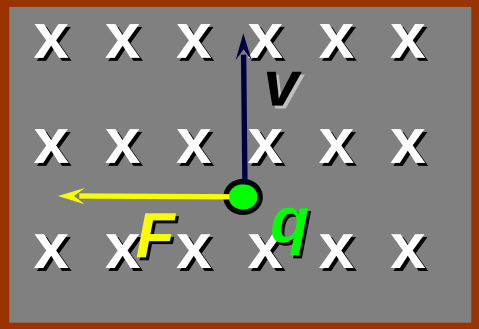

Using the right-hand rule, you can see that the magnetic force is directed to the left. Remember that the magnetic force must be perpendicular to <u>BOTH</u> the *B* field and the velocity.

ConcepTest 20.1b Magnetic Force II

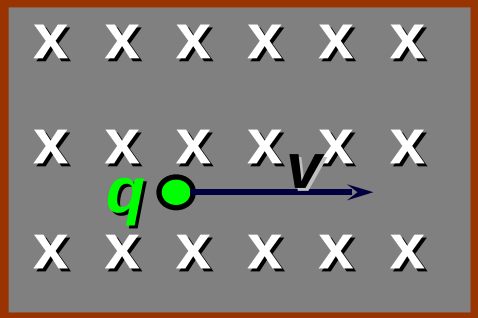

A positive charge enters a uniform magnetic field as shown. What is the direction of the magnetic force?

1) out of the page
2) into the page
3) downwards
4) upwards
5) to the left

ConcepTest 20.1b Magnetic Force II

A positive charge enters a uniform magnetic field as shown. What is the direction of the magnetic force?

1) out of the page
2) into the page
3) downwards
4) upwards
5) to the left

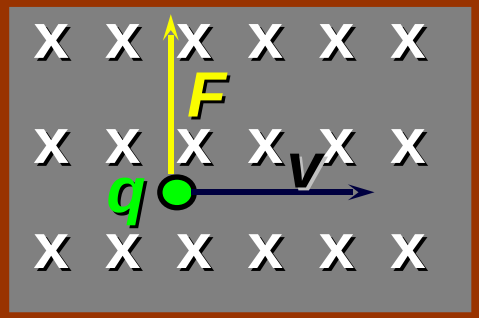

Using the right-hand rule, you can see that the magnetic force is directed **upwards**. Remember that the magnetic force must be **perpendicular to <u>BOTH</u> the *B* field and the velocity**.

ConcepTest 20.1c Magnetic Force III

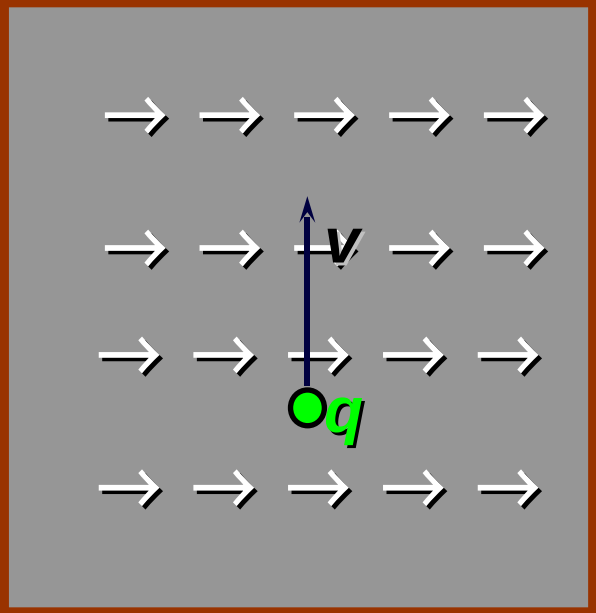

A positive charge enters a uniform magnetic field as shown. What is the direction of the magnetic force?

1) out of the page
2) into the page
3) zero
4) to the right
5) to the left

ConcepTest 20.1c Magnetic Force III

A positive charge enters a uniform magnetic field as shown. What is the direction of the magnetic force?

1) out of the page
2) into the page
3) zero
4) to the right
5) to the left

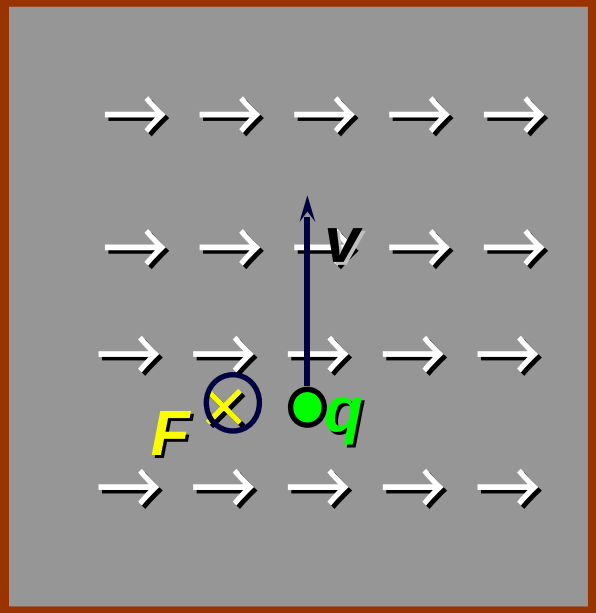

Using the right-hand rule, you can see that the magnetic force is directed **into the page**. Remember that the magnetic force must be **perpendicular to <u>BOTH</u> the *B* field and the velocity**.

ConcepTest 20.1d Magnetic Force IV

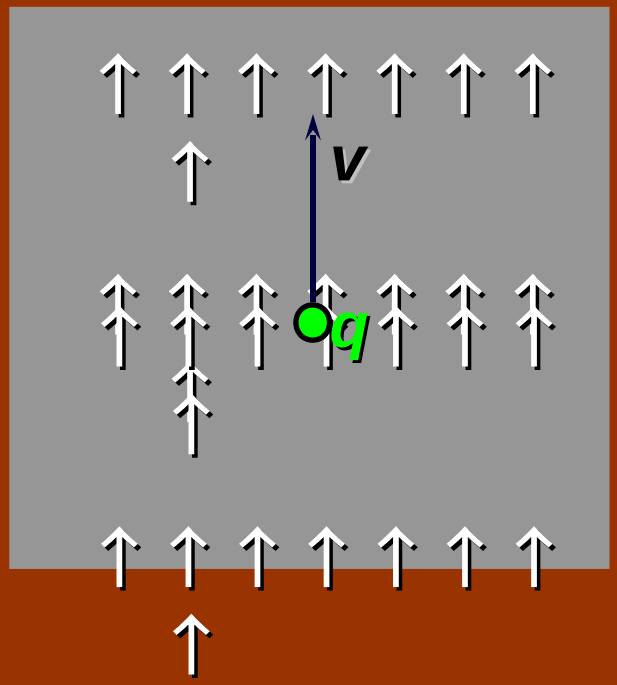

A positive charge enters a uniform magnetic field as shown. What is the direction of the magnetic force?

1) out of the page
2) into the page
3) zero
4) to the right
5) to the left

ConcepTest 20.1d Magnetic Force IV

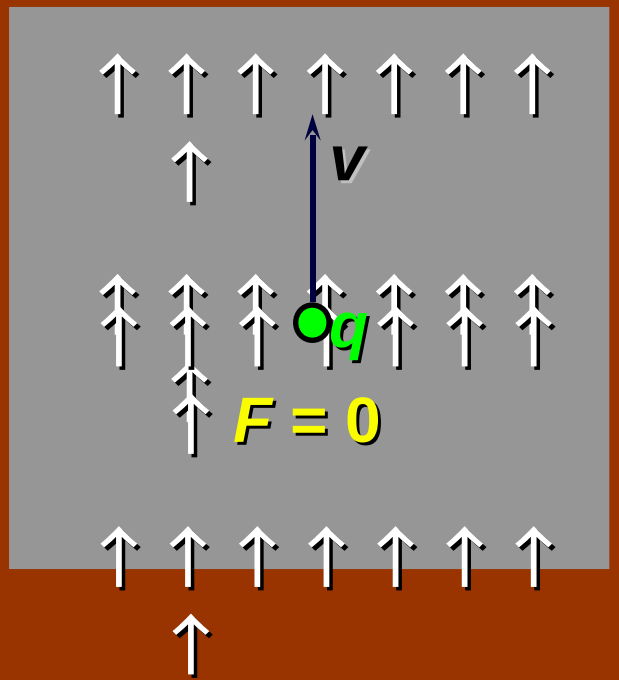

A positive charge enters a uniform magnetic field as shown. What is the direction of the magnetic force?

1) out of the page
2) into the page
3) zero
4) to the right
5) to the left

The charge is moving parallel to the magnetic field, so it does not experience any magnetic force. Remember that the magnetic force is given by: $F = v B \sin(\theta)$.

ConcepTest 20.2 Atomic Beams

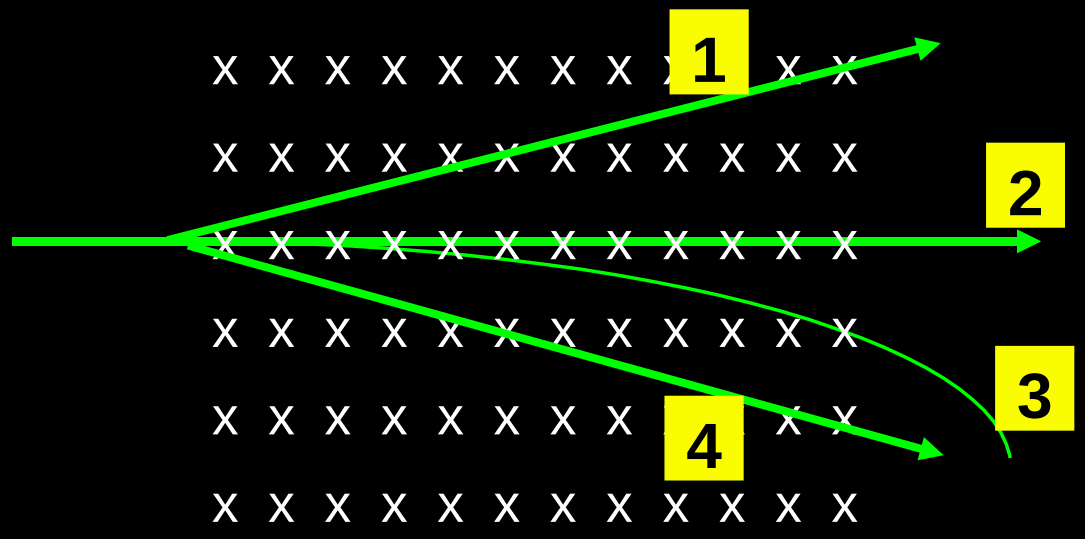

A beam of atoms enters a magnetic field region. What path will the atoms follow?

ConcepTest 20.2 Atomic Beams

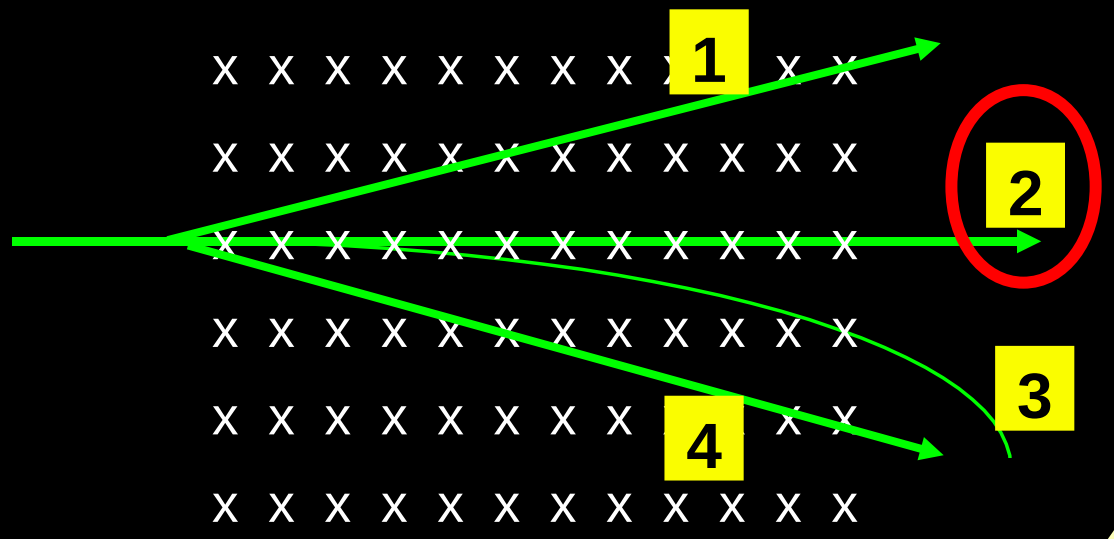

A beam of atoms enters a magnetic field region. What path will the atoms follow?

Atoms are **neutral** objects whose net charge is **zero**. Thus they do not experience a magnetic force.

Follow-up: What charge would follow path #3? What about path #1?

ConcepTest 20.3 Magnetic Field

A proton beam enters into a magnetic field region as shown below. What is the direction of the magnetic field *B*?

1) + *y*
2) – *y*
3) + *x*
4) + *z* (out of page)
5) – *z* (into page)

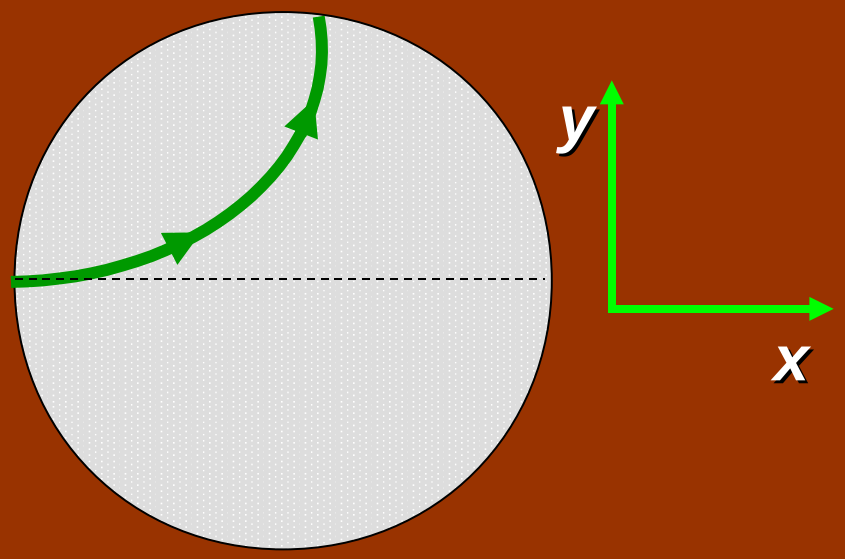

ConcepTest 20.3 Magnetic Field

A proton beam enters into a magnetic field region as shown below. What is the direction of the magnetic field *B*?

1) + *y*
2) – *y*
3) + *x*
4) + *z* (out of page)
5) – *z* (into page)

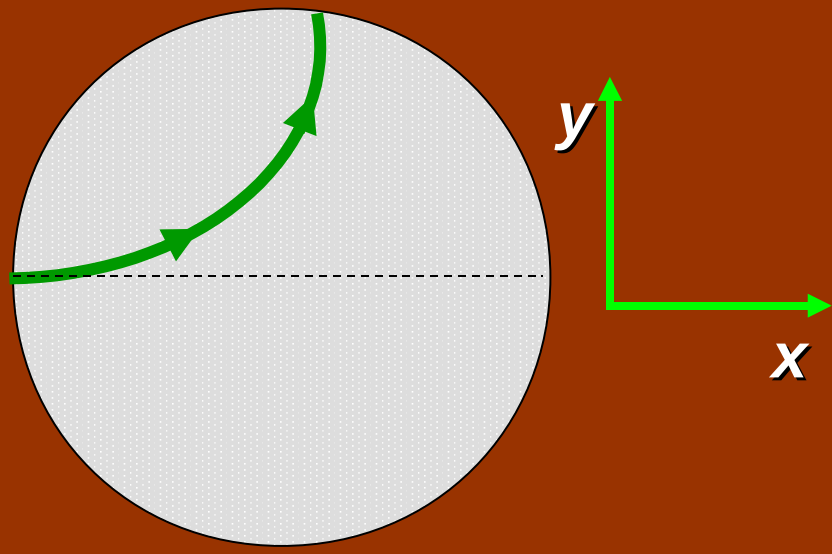

The picture shows the force acting in the +*y* direction. Applying the right-hand rule leads to a B field that points into the page. The B field must be out of the plane because $B \perp v$ and $B \perp F$.

Follow-up: What would happen to a beam of atoms?

ConcepTest 20.4a Mass Spectrometer I

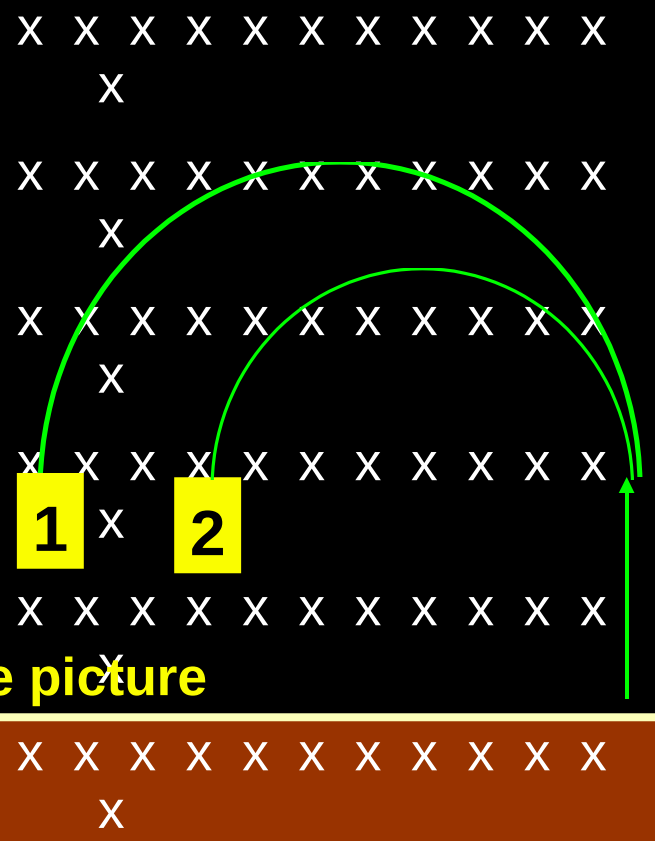

Two particles of the *same mass* enter a magnetic field with the *same speed* and follow the paths shown. Which particle has the *bigger charge*?

3) both charges are equal

4) impossible to tell from the picture

ConcepTest 20.4a Mass Spectrometer I

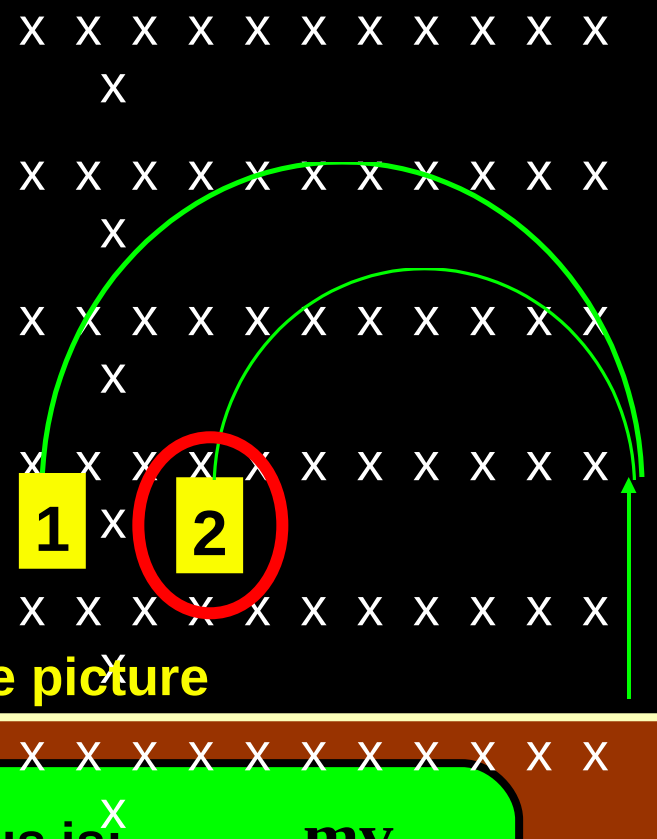

Two particles of the *same mass* enter a magnetic field with the *same speed* and follow the paths shown. Which particle has the *bigger charge*?

3) both charges are equal

4) impossible to tell from the picture

The relevant equation for us is:

$$R = \frac{mv}{qB}$$

According to this equation, the bigger the charge, the smaller the radius.

Follow-up: What is the sign of the charges in the picture?

ConcepTest 20.4b Mass Spectrometer II

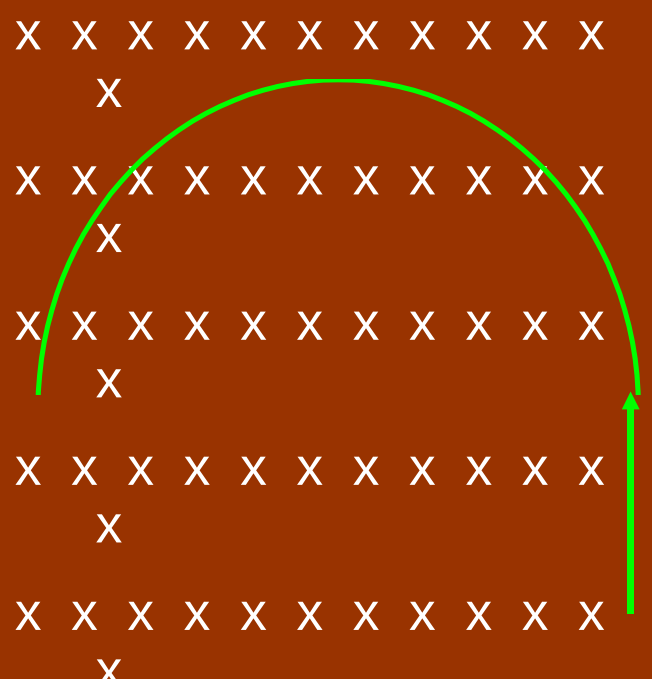

A proton enters a uniform magnetic field that is perpendicular to the proton's velocity. What happens to the kinetic energy of the proton?

1) it increases
2) it decreases
3) it stays the same
4) depends on the velocity direction
5) depends on the *B* field direction

ConcepTest 20.4b Mass Spectrometer II

A proton enters a uniform magnetic field that is perpendicular to the proton's velocity. What happens to the kinetic energy of the proton?

1) it increases
2) it decreases
3) it stays the same
4) depends on the velocity direction
5) depends on the *B* field direction

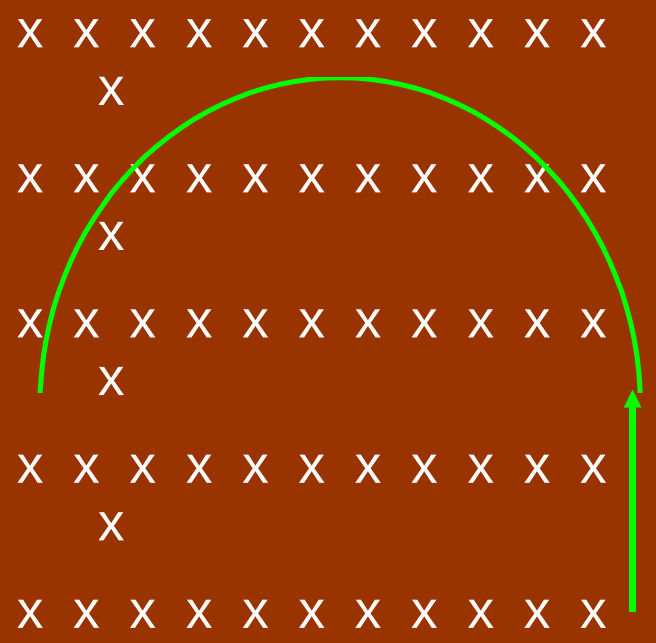

The velocity of the proton changes direction but the magnitude (speed) doesn't change. Thus the kinetic energy stays the same.

ConcepTest 20.5 Velocity Selector

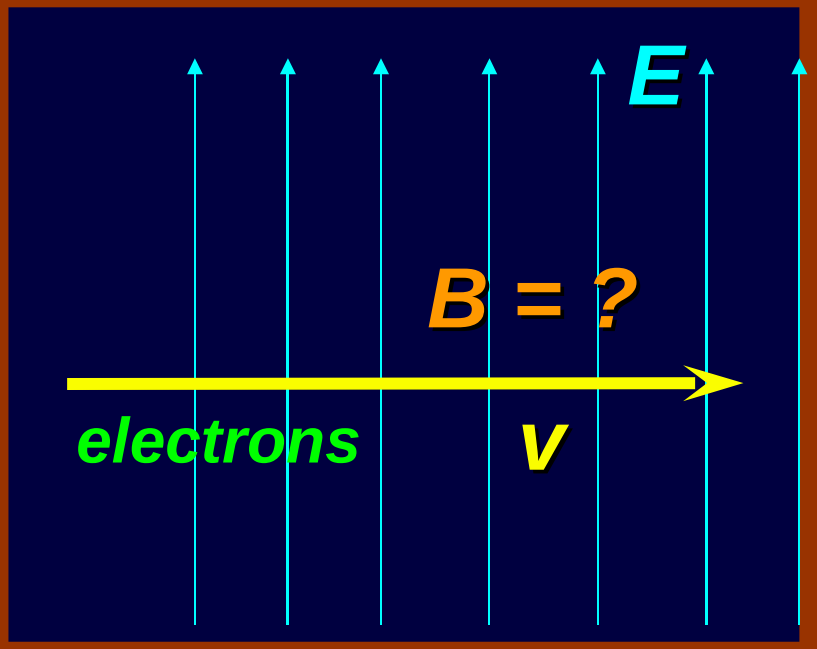

What direction would a *B* field have to point for a beam of *electrons* moving to the right to go *undeflected* through a region where there is a uniform *electric field* pointing vertically upward?

1) up (parallel to *E*)
2) down (antiparallel to *E*)
3) into the page
4) out of the page
5) impossible to accomplish

ConcepTest 20.5 Velocity Selector

What direction would a *B* field have to point for a beam of *electrons* moving to the right to go *undeflected* through a region where there is a uniform *electric field* pointing vertically upward?

1) up (parallel to *E*)
2) down (antiparallel to *E*)
3) into the page
4) out of the page
5) impossible to accomplish

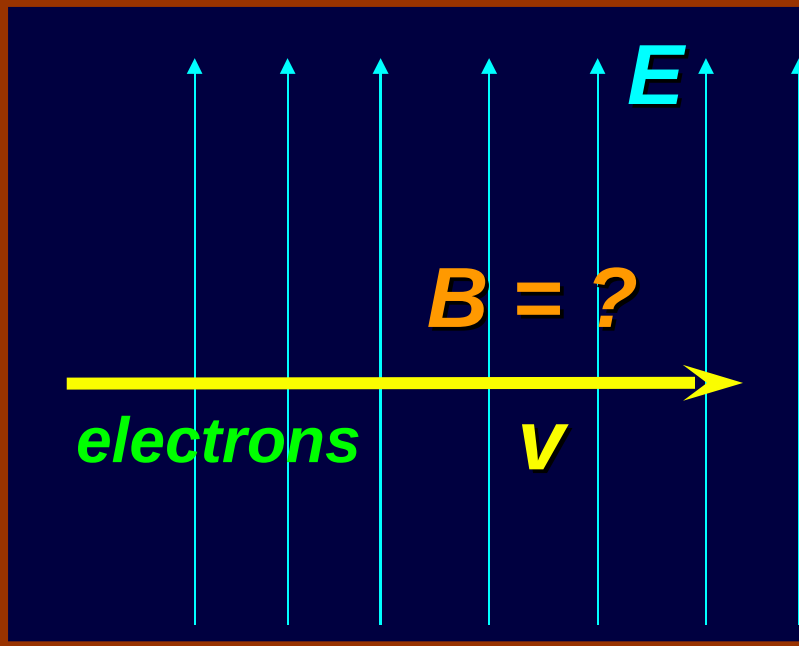

Without a *B* field, the electrons feel an electric force *downwards*. In order to compensate, the magnetic force has to point *upwards*. Using the right-hand rule and the fact that the electrons are *negatively charged* leads to a *B* field pointing *out of the page*.

ConcepTest 20.6a Magnetic Force on a Wire I

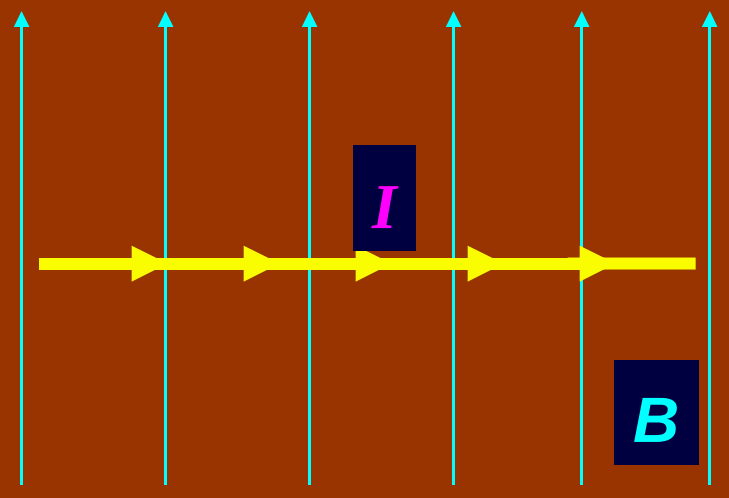

A horizontal wire carries a current and is in a vertical magnetic field. What is the direction of the force on the wire?

1) left
2) right
3) zero
4) into the page
5) out of the page

ConcepTest 20.6a Magnetic Force on a Wire I

A horizontal wire carries a current and is in a vertical magnetic field. What is the direction of the force on the wire?

1) left
2) right
3) zero
4) into the page
5) out of the page

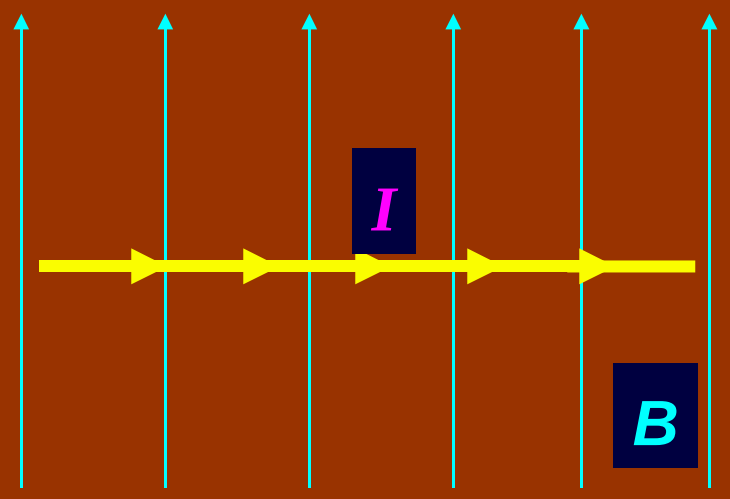

Using the right-hand rule, we see that the magnetic force must point out of the page. Since *F* must be perpendicular to both *I* and *B*, you should realize that *F* cannot be in the plane of the page at all.

ConcepTest 20.6b Magnetic Force on a Wire II

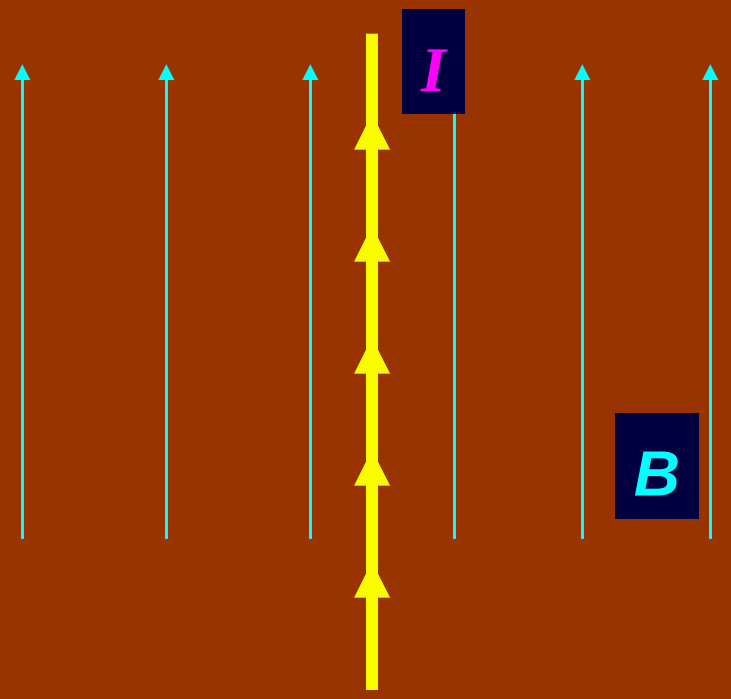

A horizontal wire carries a current and is in a vertical magnetic field. What is the direction of the force on the wire?

1) left
2) right
3) zero
4) into the page
5) out of the page

ConcepTest 20.6b Magnetic Force on a Wire II

A horizontal wire carries a current and is in a vertical magnetic field. What is the direction of the force on the wire?

1) left
2) right
3) zero
4) into the page
5) out of the page

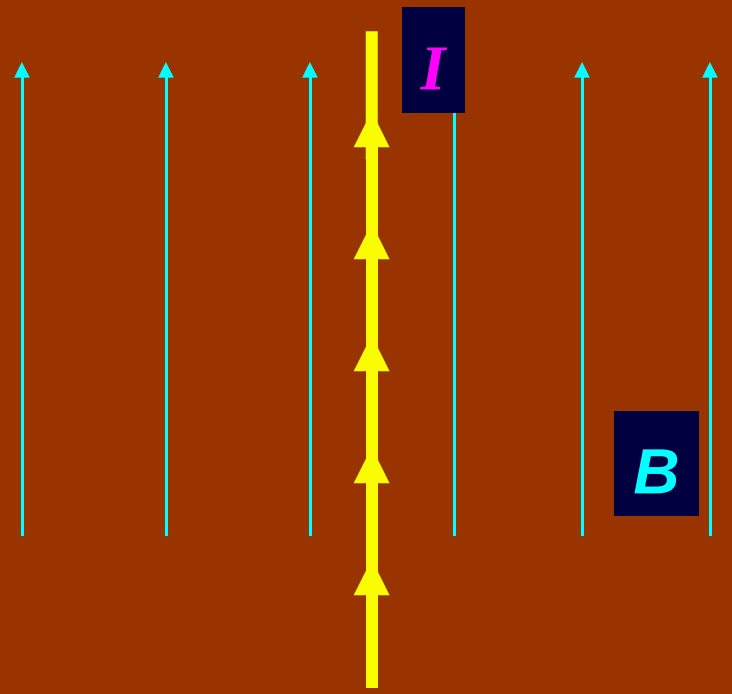

When the current is **parallel** to the magnetic field lines, the force on the wire is ***zero***.

ConcepTest 20.7a Magnetic Force on a Loop I

A rectangular current loop is in a uniform magnetic field. What is the direction of the net force on the loop?

1) + *x*
2) + *y*
3) zero
4) - *x*
5) - *y*

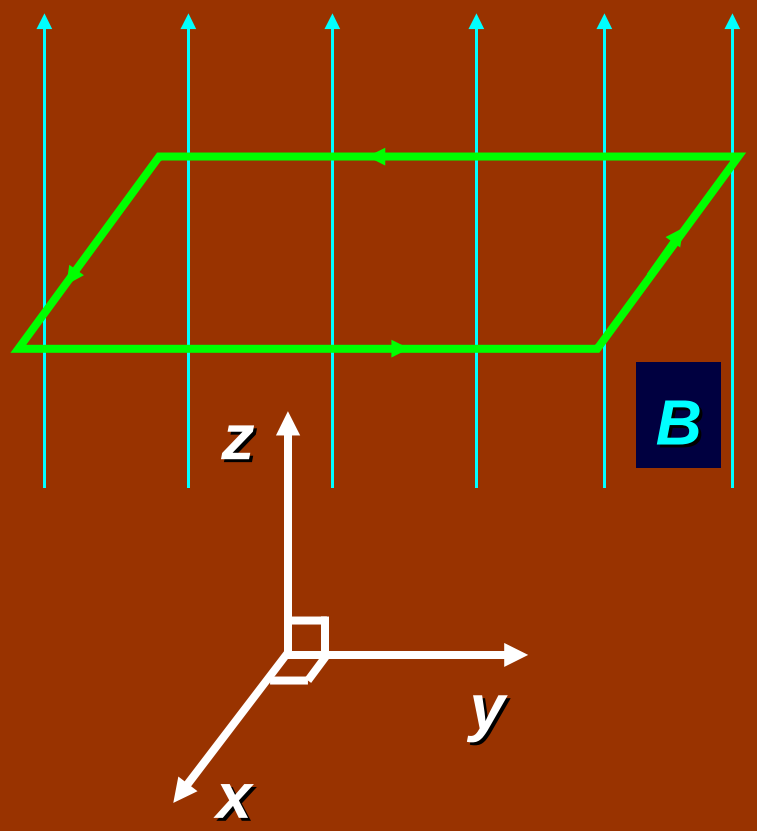

ConcepTest 20.7a Magnetic Force on a Loop I

A rectangular current loop is in a uniform magnetic field. What is the direction of the net force on the loop?

1) + *x*
2) + *y*
3) zero
4) - *x*
5) - *y*

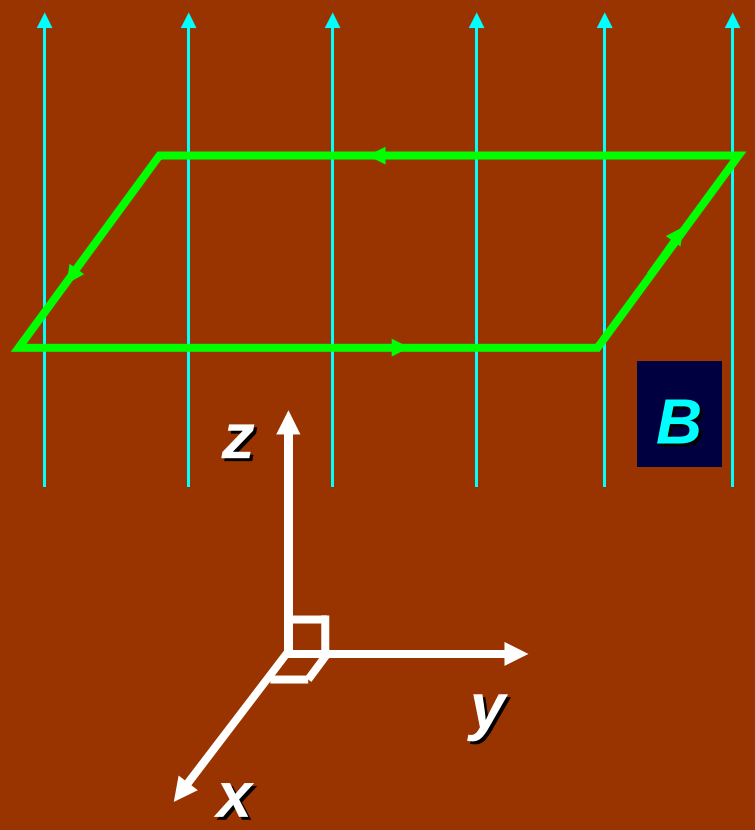

Using the right-hand rule, we find that each of the four wire segments will experience a force *outwards* from the center of the loop. Thus, the forces of the opposing segments cancel, so the net force is zero.

ConcepTest 20.7b Magnetic Force on a Loop II

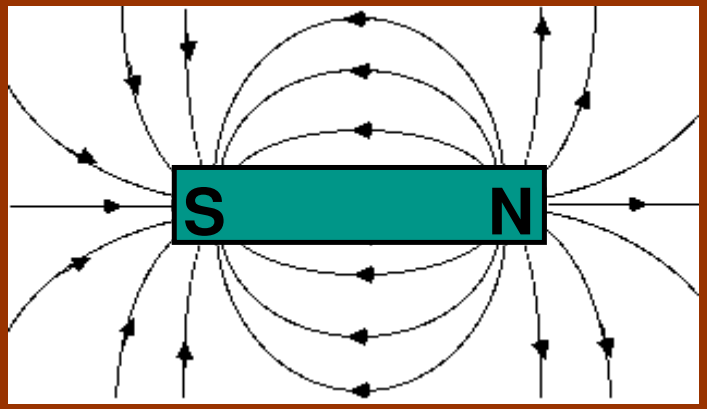

If there is a current in the loop in the direction shown, the loop will:

1) move up
2) move down
3) rotate clockwise
4) rotate counterclockwise
5) both rotate and move

B field out of North
B field into South

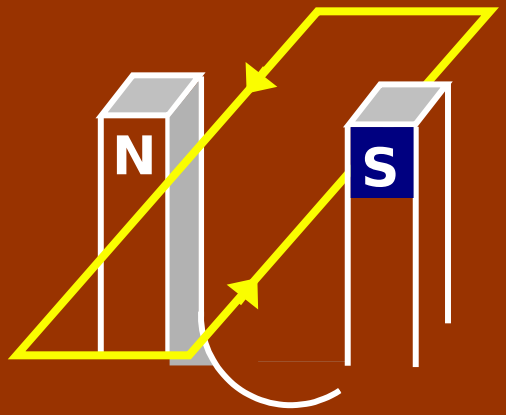

ConcepTest 20.7b Magnetic Force on a Loop II

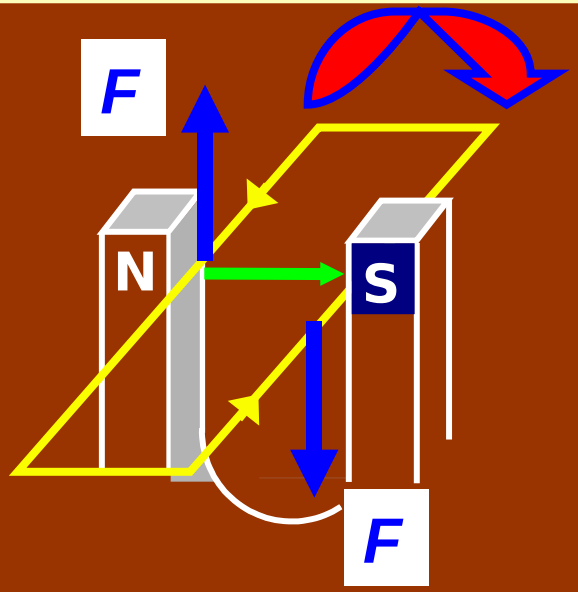

If there is a current in the loop in the direction shown, the loop will:

1) move up
2) move down
3) rotate clockwise
4) rotate counterclockwise
5) both rotate and move

Look at the North Pole: here the magnetic field points to the ***right*** and the current points ***out of the page***. The right-hand rule says that the force must point ***up***. At the south pole, the same logic leads to a ***downward*** force. Thus the loop rotates ***clockwise***.

ConcepTest 20.8a Magnetic Field of a Wire I

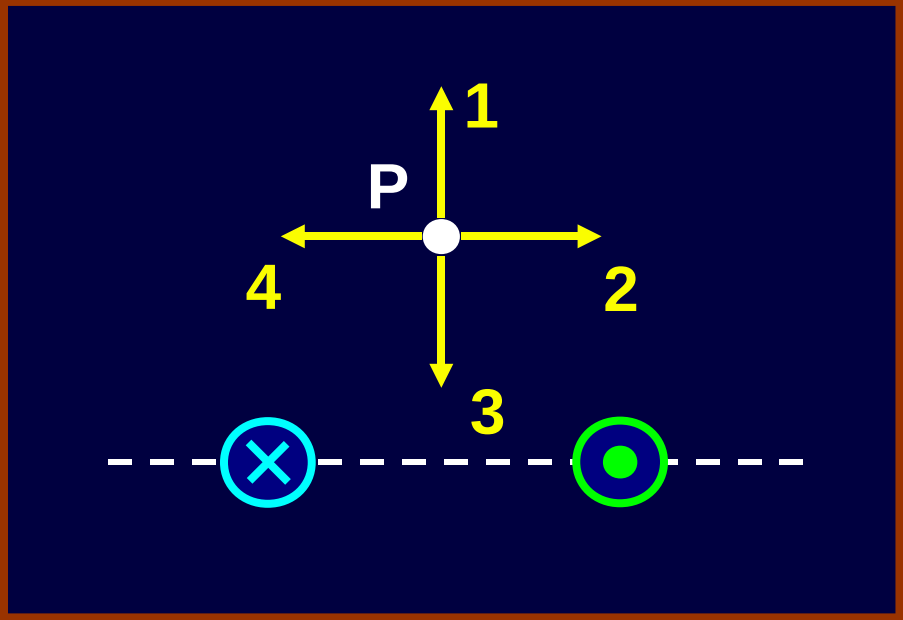

If the currents in these wires have the same magnitude, but opposite directions, what is the direction of the magnetic field at point P?

1) direction 1
2) direction 2
3) direction 3
4) direction 4
5) the *B* field is zero

ConcepTest 20.8a Magnetic Field of a Wire I

If the currents in these wires have the same magnitude, but opposite directions, what is the direction of the magnetic field at point P?

1) direction 1
2) direction 2
3) direction 3
4) direction 4
5) the *B* field is zero

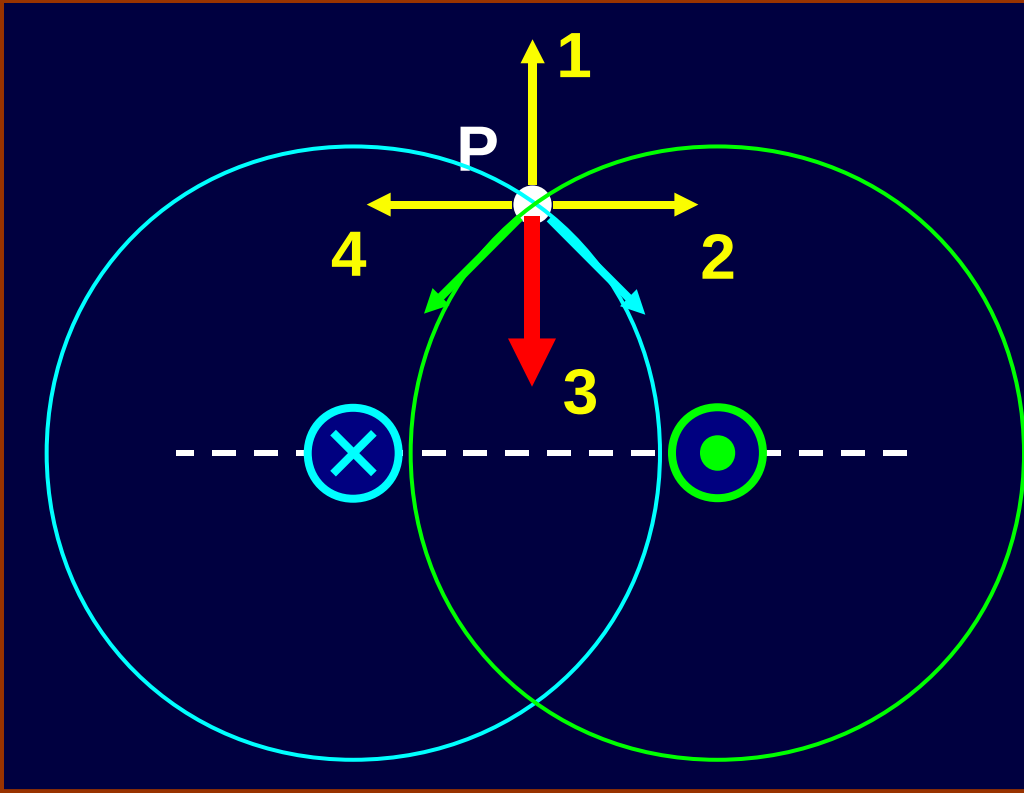

Using the right-hand rule, we can sketch the *B* fields due to the two currents. Adding them up as vectors gives a total magnetic field pointing downward.

ConcepTest 20.8b Magnetic Field of a Wire II

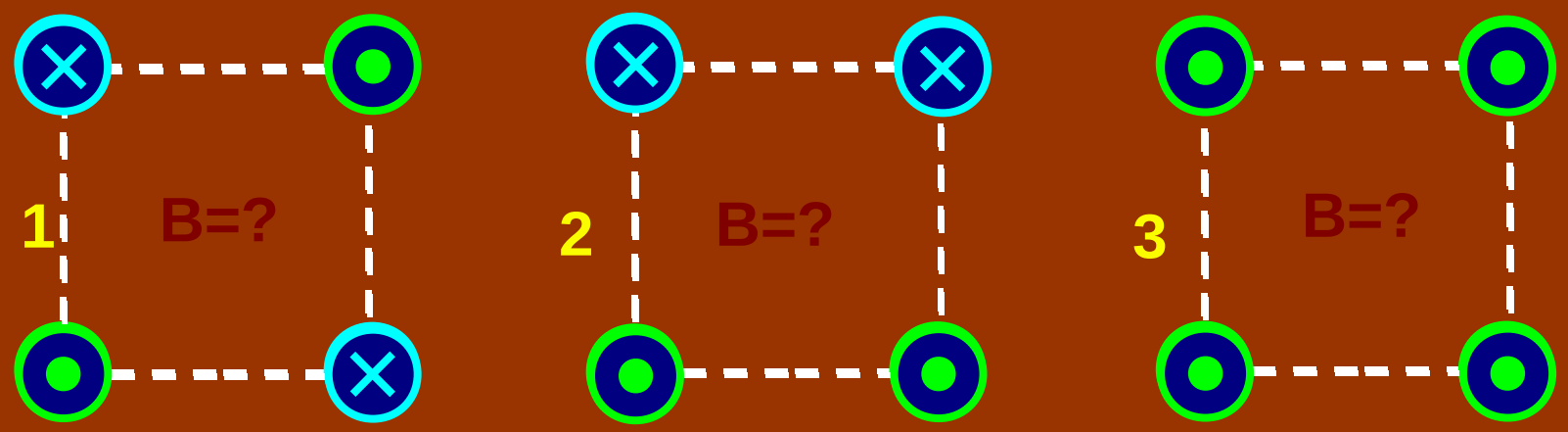

Each of the wires in the figures below carry the same current, either into or out of the page. In which case is the magnetic field at the center of the square greatest?

1) arrangement 1
2) arrangement 2
3) arrangement 3
4) same for all

ConcepTest 20.8b Magnetic Field of a Wire II

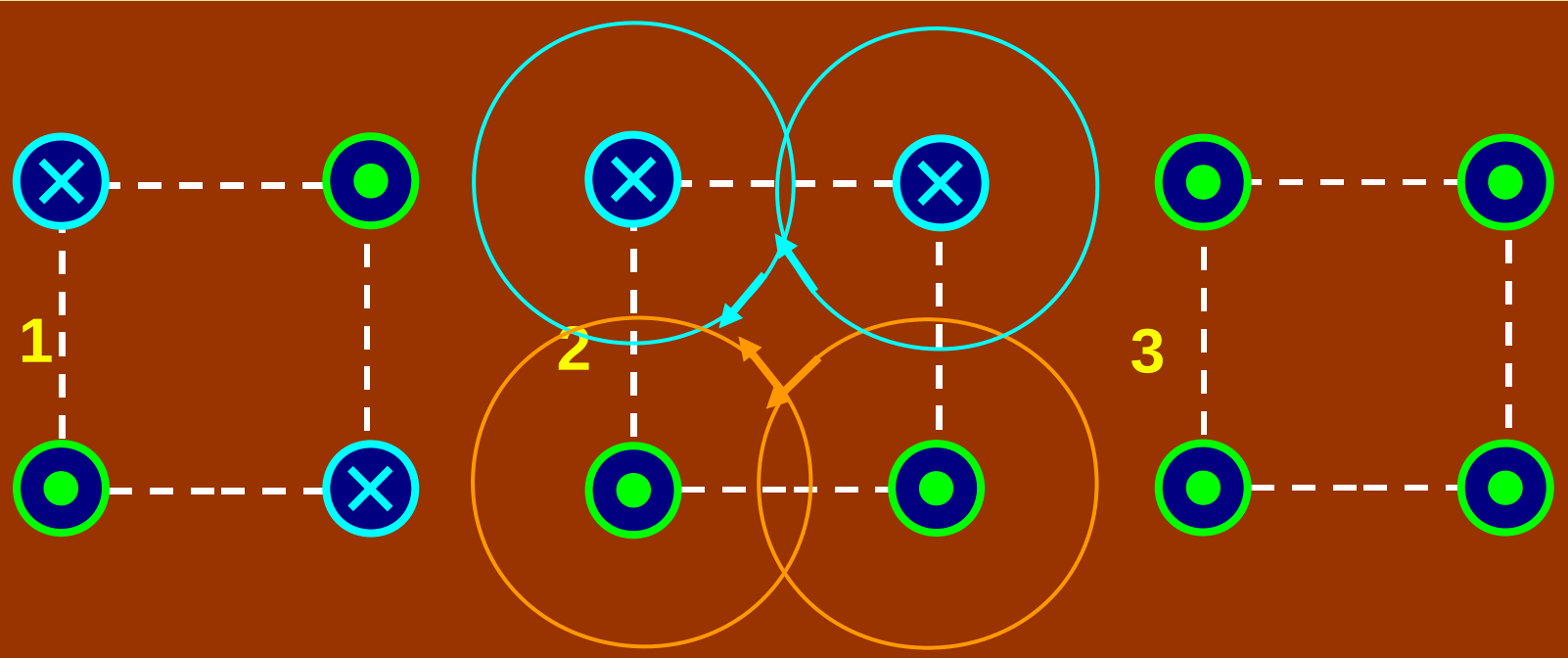

Each of the wires in the figures below carry the same current, either into or out of the page. In which case is the magnetic field at the center of the square greatest?

1) arrangement 1
2) arrangement 2
3) arrangement 3
4) same for all

ConcepTest 20.9a Field and Force I

A positive charge moves parallel to a wire. If a current is suddenly turned on, which direction will the force act?

1) + *z* (out of page)
2) - *z* (into page)
3) + *x*
4) - *x*
5) - *y*

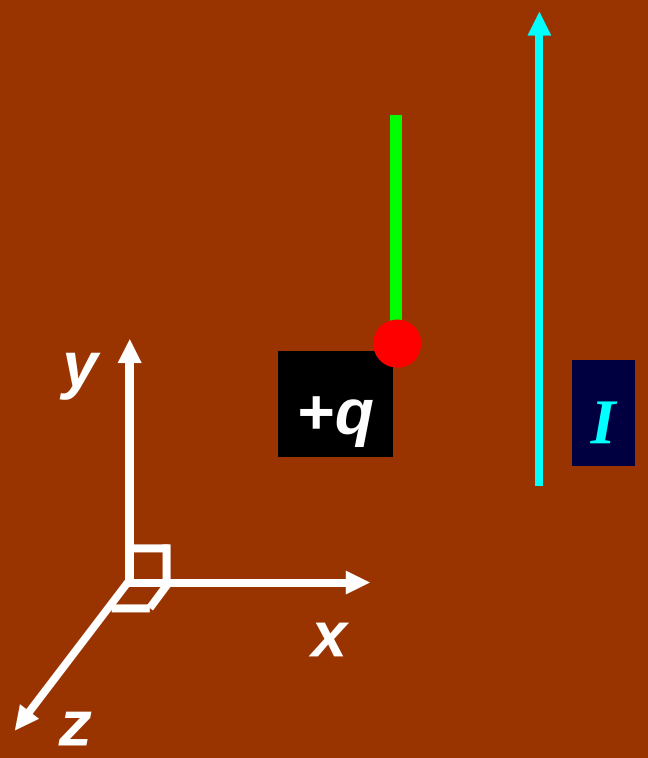

ConcepTest 20.9a Field and Force I

A positive charge moves parallel to a wire. If a current is suddenly turned on, which direction will the force act?

1) + *z* (out of page)
2) - *z* (into page)
3) + *x*
4) - *x*
5) - *y*

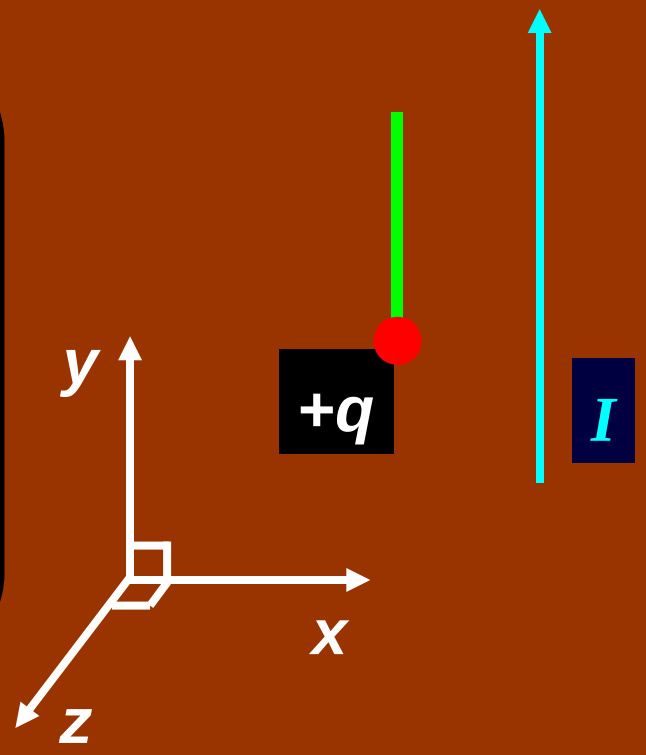

Using the right-hand rule to determine the magnetic field produced by the wire, we find that at the position of the charge +*q* (to the left of the wire) the *B* field ***points out of the page***. Applying the right-hand rule again for the magnetic force on the charge, we find that +*q* experiences a force in the ***+x direction***.

ConcepTest 20.9b Field and Force II

Two straight wires run parallel to each other, each carrying a current in the direction shown below. The two wires experience a force in which direction?

1) toward each other
2) away from each other
3) there is no force

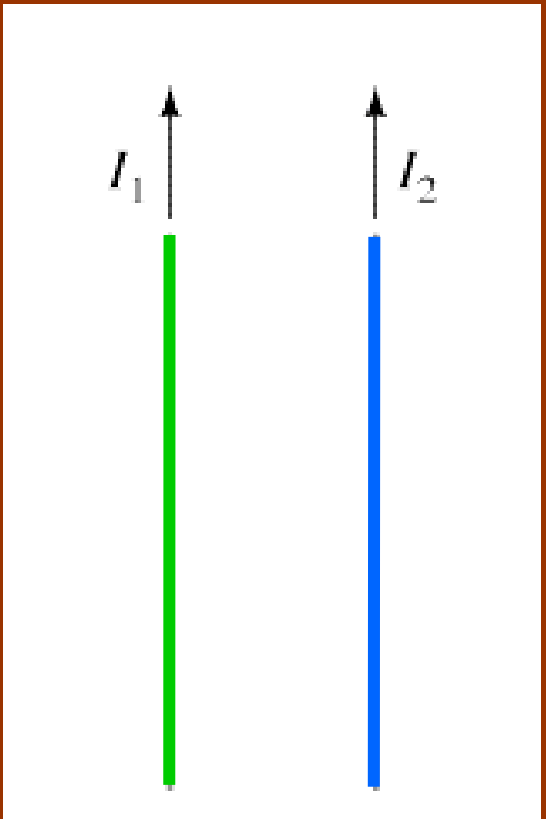

ConcepTest 20.9b Field and Force II

Two straight wires run parallel to each other, each carrying a current in the direction shown below. The two wires experience a force in which direction?

1) toward each other
2) away from each other
3) there is no force

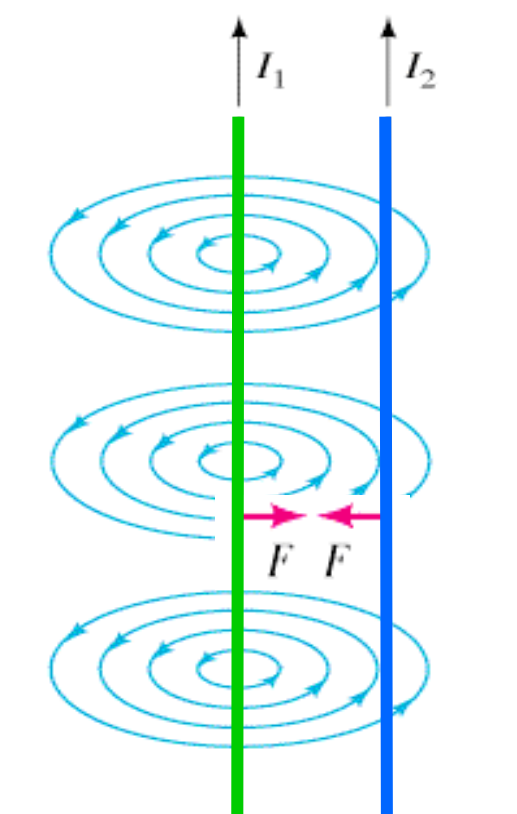

The current in each wire produces a magnetic field that is felt by the current of the other wire. Using the right-hand rule, we find that each wire experiences a force toward the other wire (i.e., an attractive force) when the currents are parallel (as shown).

Follow-up: What happens when one of the currents is turned off?

ConcepTest 20.10 Current Loop

What is the direction of the magnetic field at the center (point P) of the square loop of current?

1) left
2) right
3) zero
4) into the page
5) out of the page

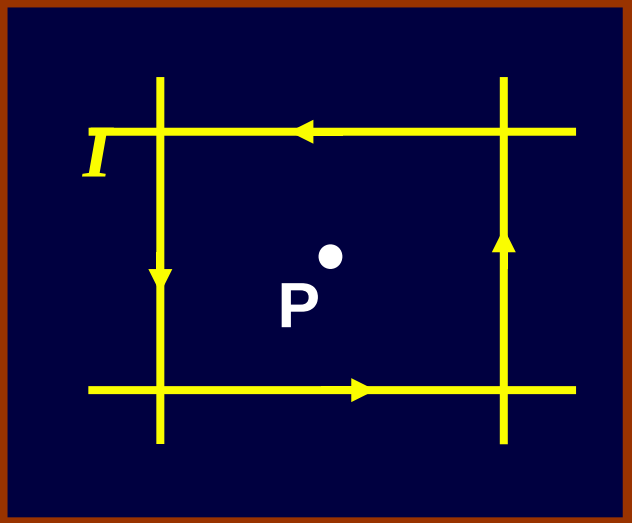

ConcepTest 20.10 Current Loop

What is the direction of the magnetic field at the center (point P) of the square loop of current?

1) left
2) right
3) zero
4) into the page
5) out of the page

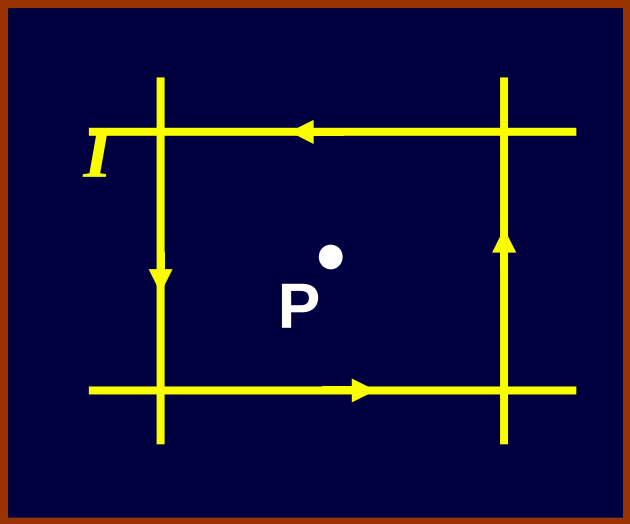

Use the right-hand rule for each wire segment to find that each segment has its *B* field pointing out of the page at point P.